Time Signatures
8. Irregular Time Groupings

1)

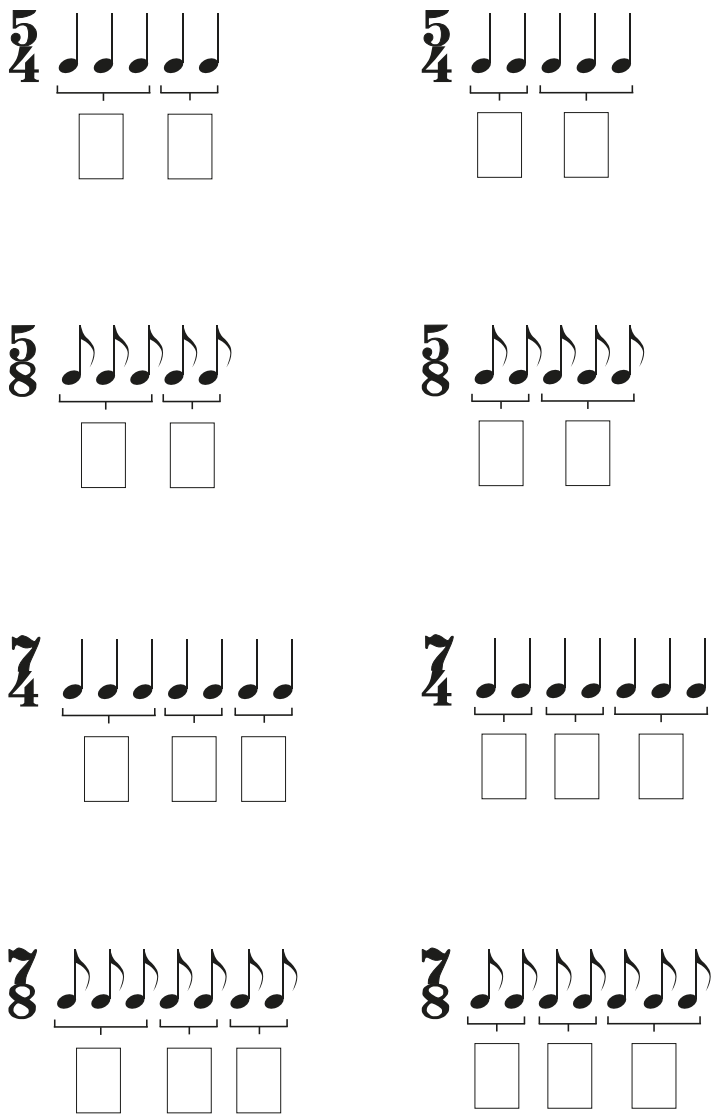

Finish each diagram to show the strong beats for each irregular time signature.

2)

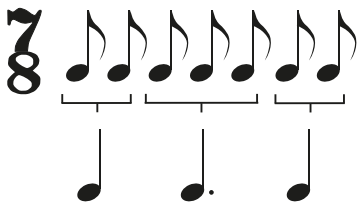

Explain what is wrong with the diagram below.

MUSIC THEORY FOUNDATIONS

3) Match each time signature to its name.

$\frac{7}{8}$	$\frac{12}{8}$	$\frac{5}{8}$	$\frac{4}{2}$
Irregular Quintuple	Irregular Septuple	Simple Quadruple	Compound Quadruple

4)

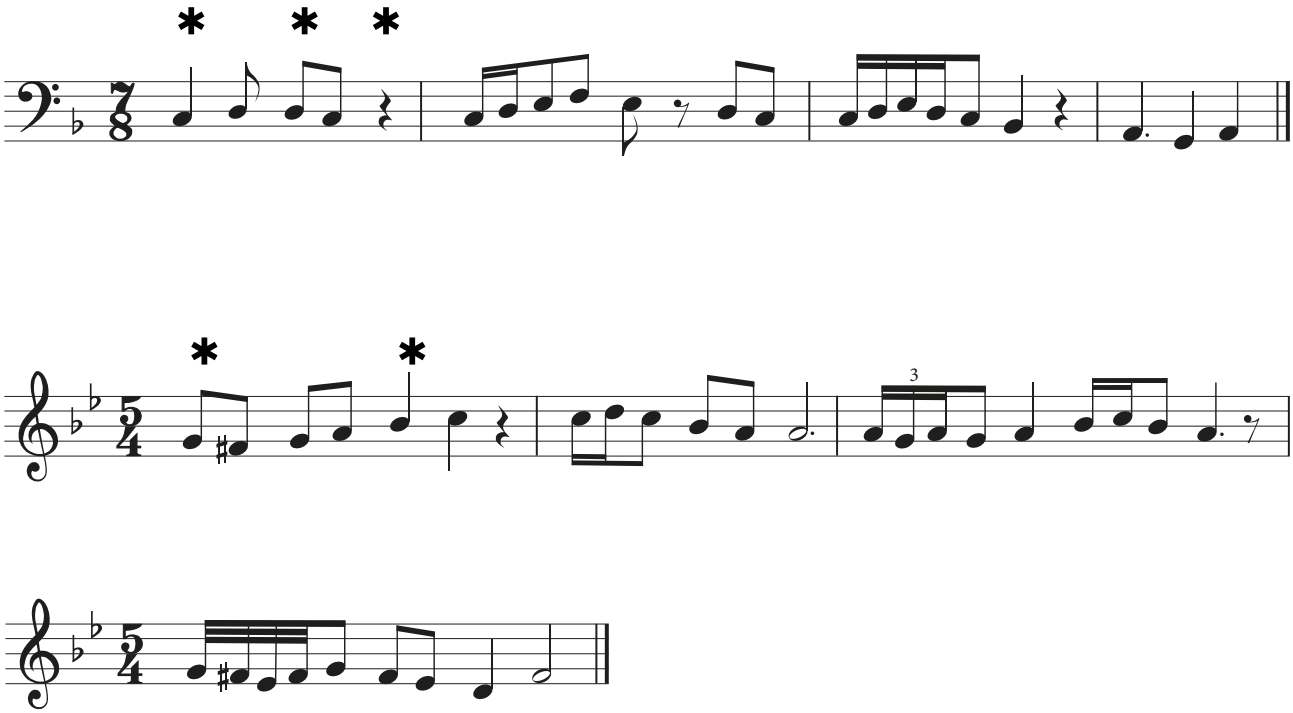

Label the strong beats. The first bar in each question has been completed for you.